Telling the Time

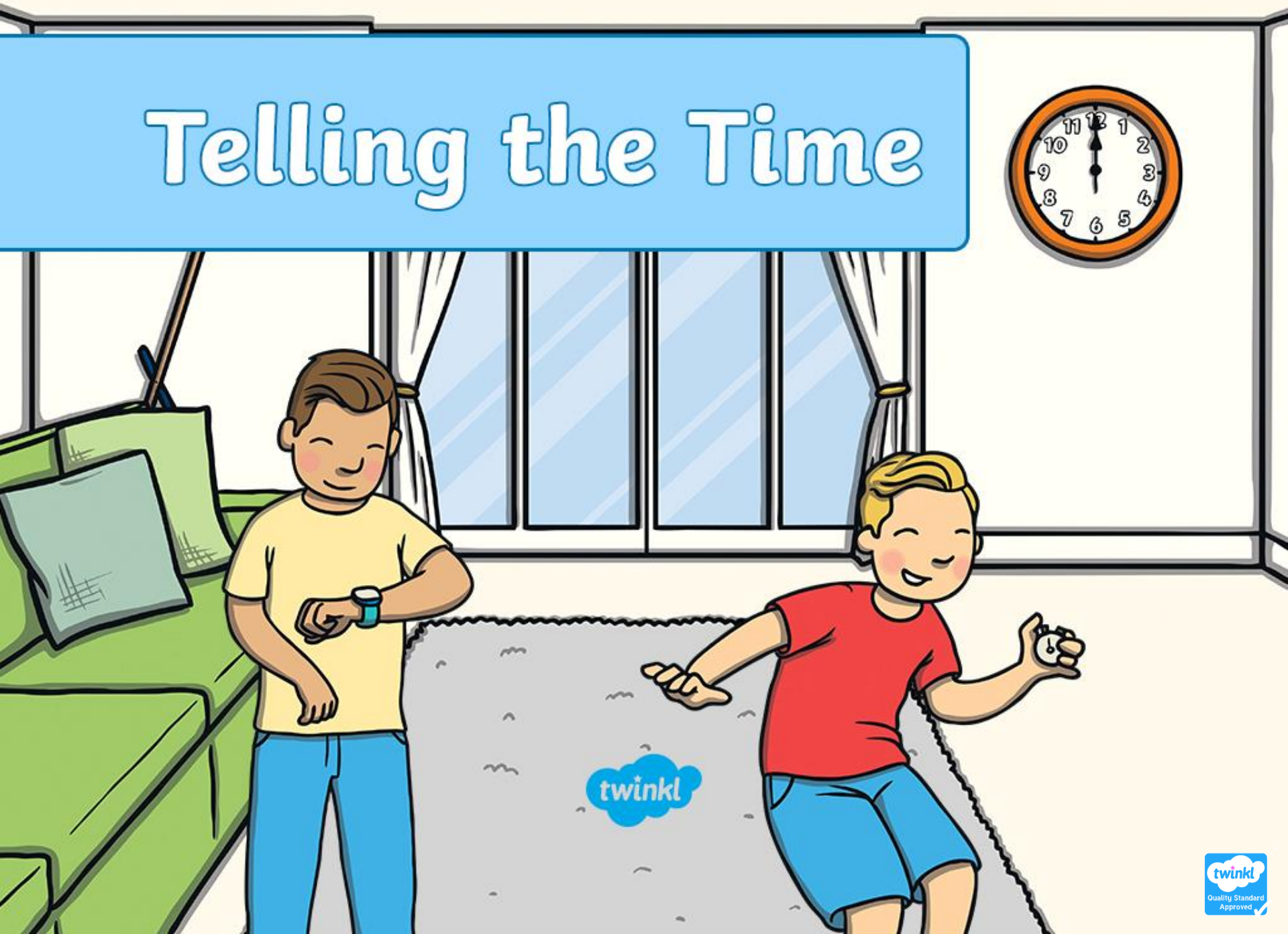

Hours and Minutes

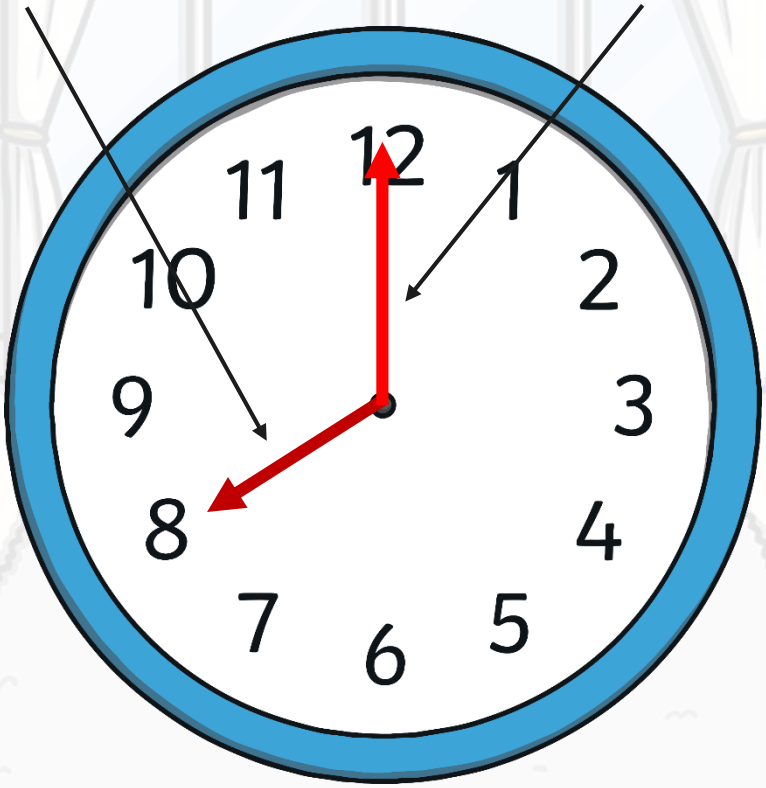

This is the **hour** hand.

It is the shortest hand on the clock.

This is the **minute** hand.

It is longer than the hour hand.

twinkl.com

Hours and Minutes

When the minute hand is pointing to 12, it is showing a full hour. We call this time '**o'clock**'.

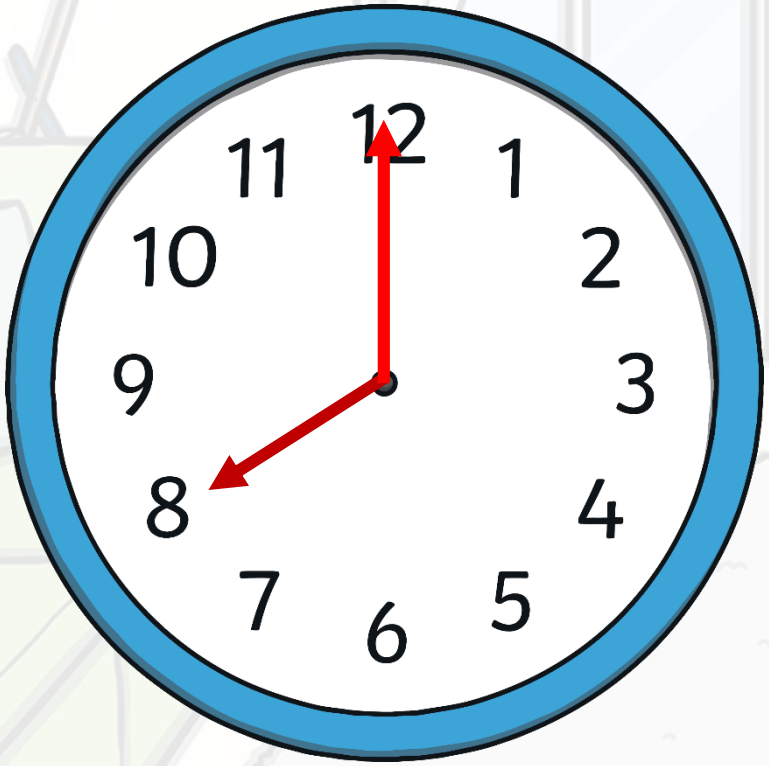

On this clock, the hour hand is pointing at the 8 and the minute hand is pointing to the 12.

This clock is showing that the time is **8 o'clock**.

twinkl.com

What Time Is It?

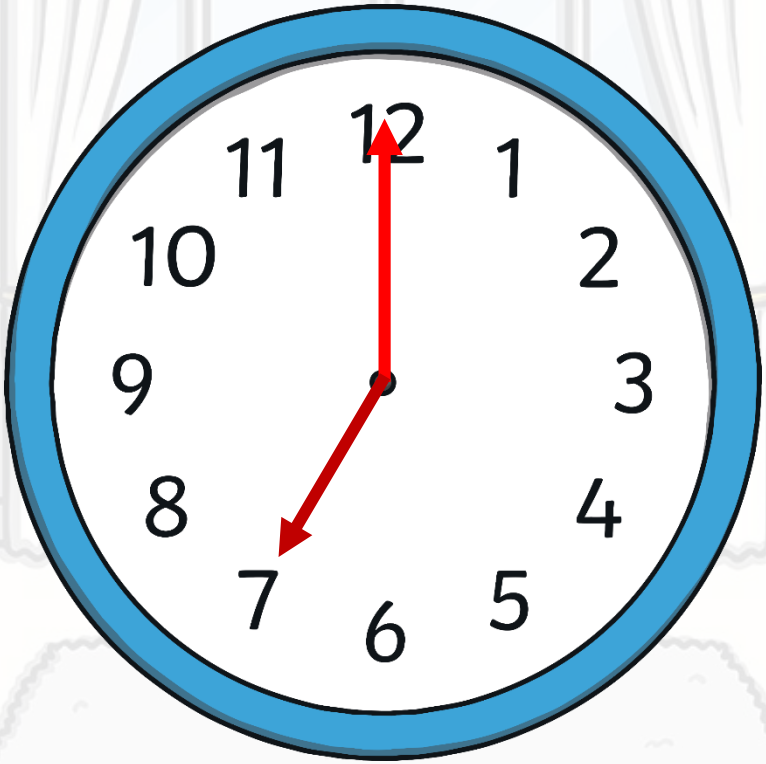

It is 7 o'clock.

twinkl.com

What Time Is It?

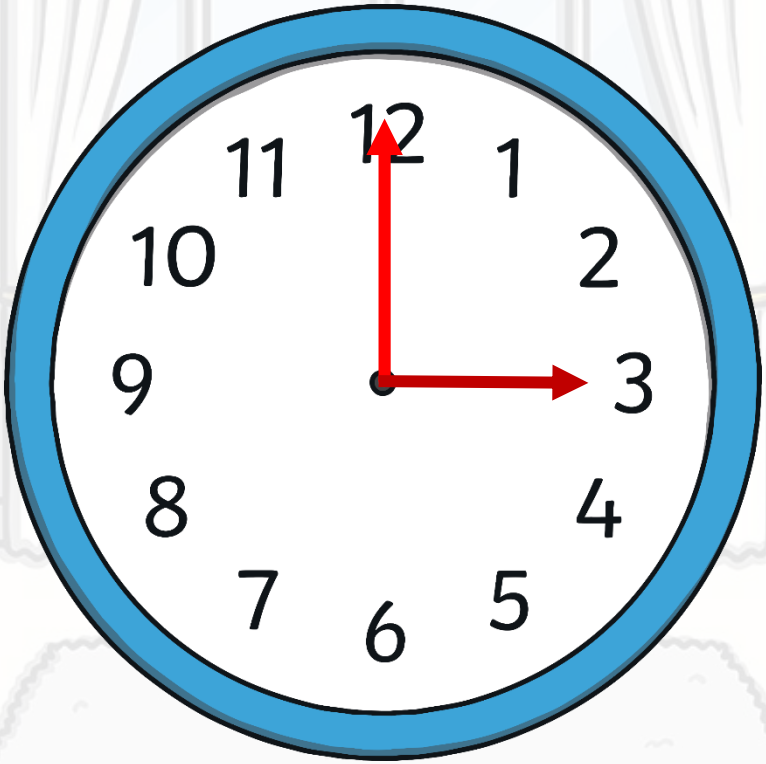

It is 3 o'clock.

twinkl.com

What Time Is It?

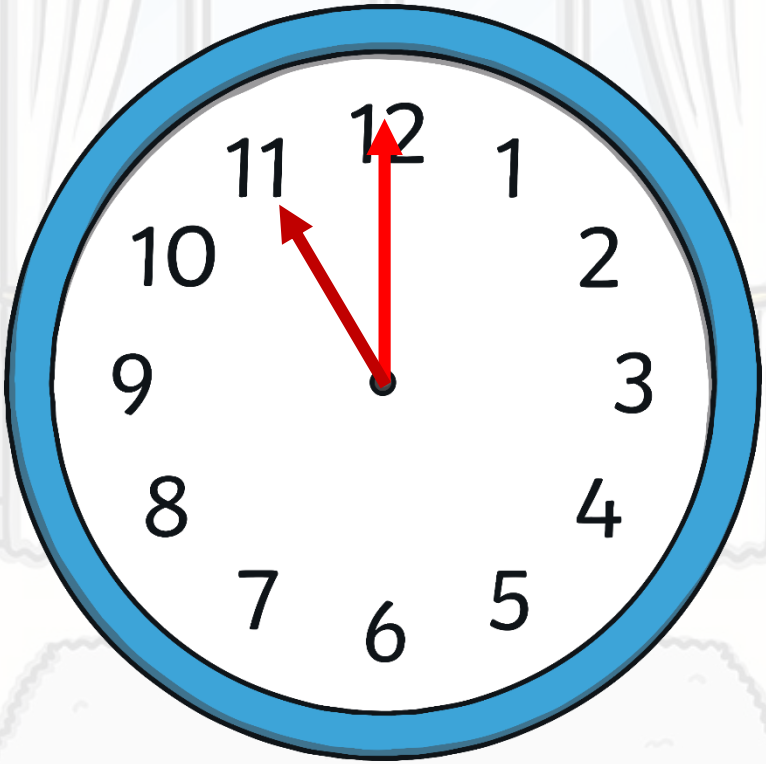

It is 11 o'clock.

twinkl.com

What Time Is It?

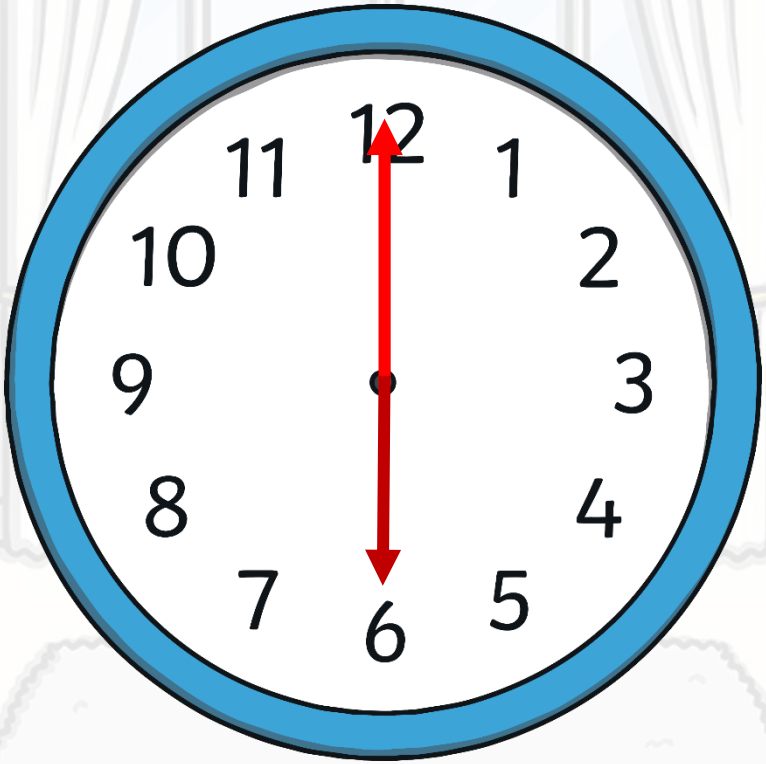

It is 6 o'clock.

twinkl.com

What Time Is It?

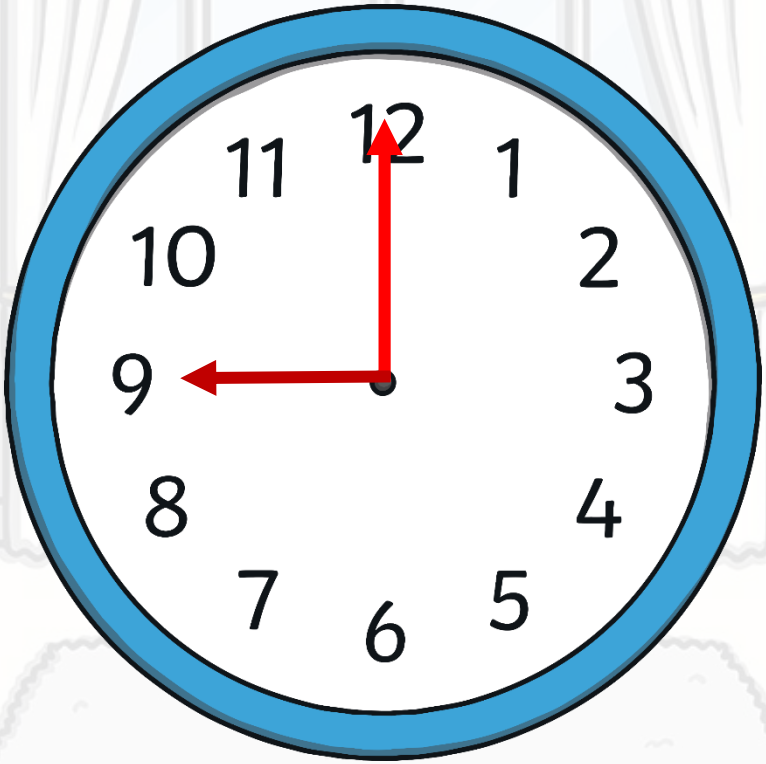

It is 9 o'clock.

twinkl.com

What Time Is It?

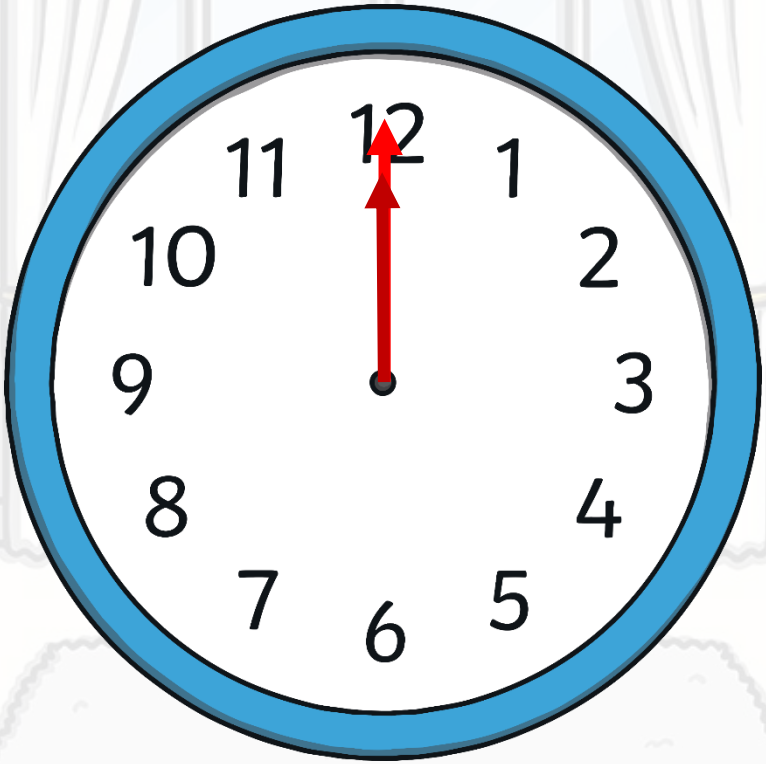

It is 12 o'clock.

twinkl.com

What Time Is It?

Which clock shows 10 o'clock?

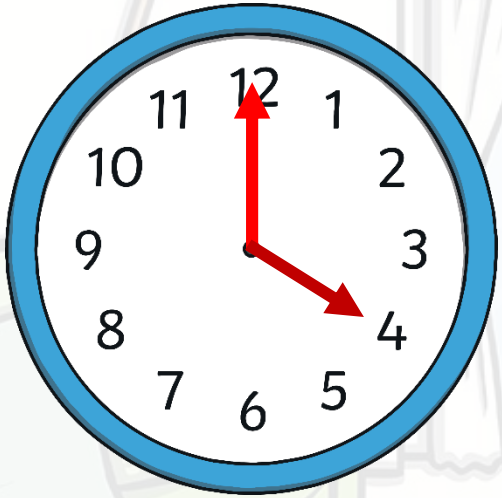

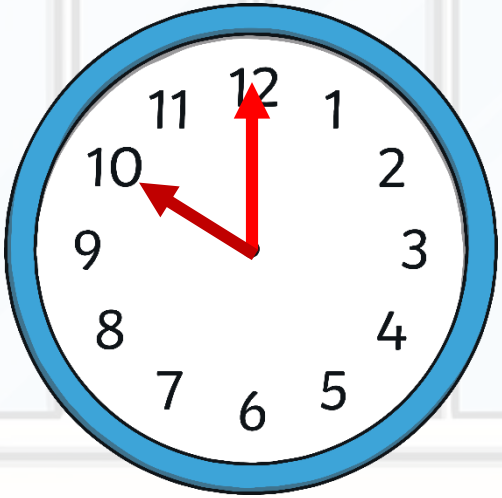

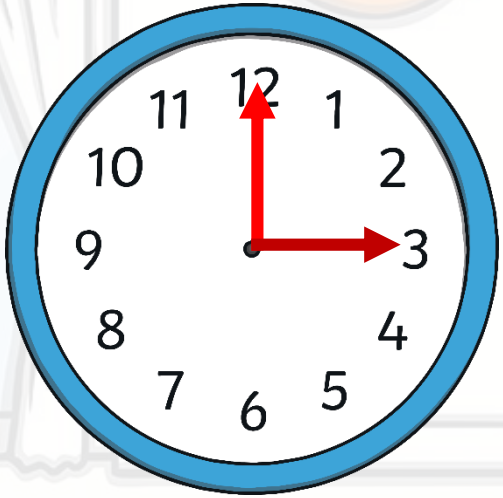

twinkl.com

What Time Is It?

Which clock shows 3 o'clock?

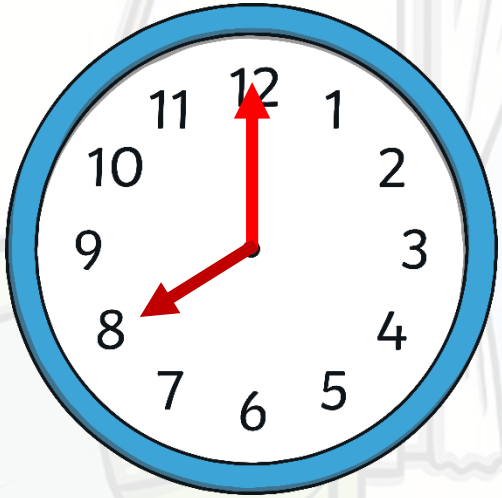

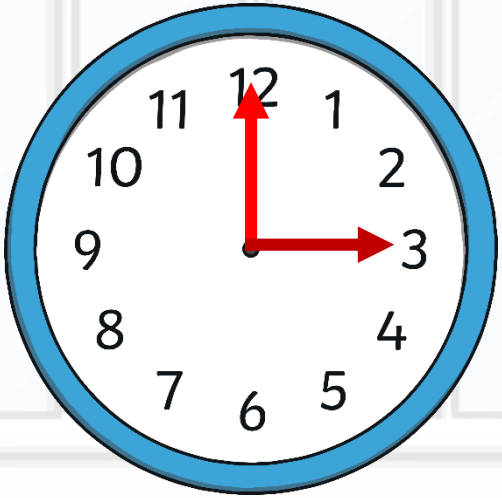

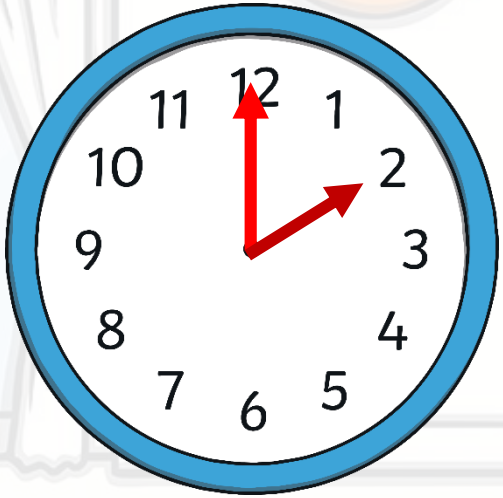

twinkl.com