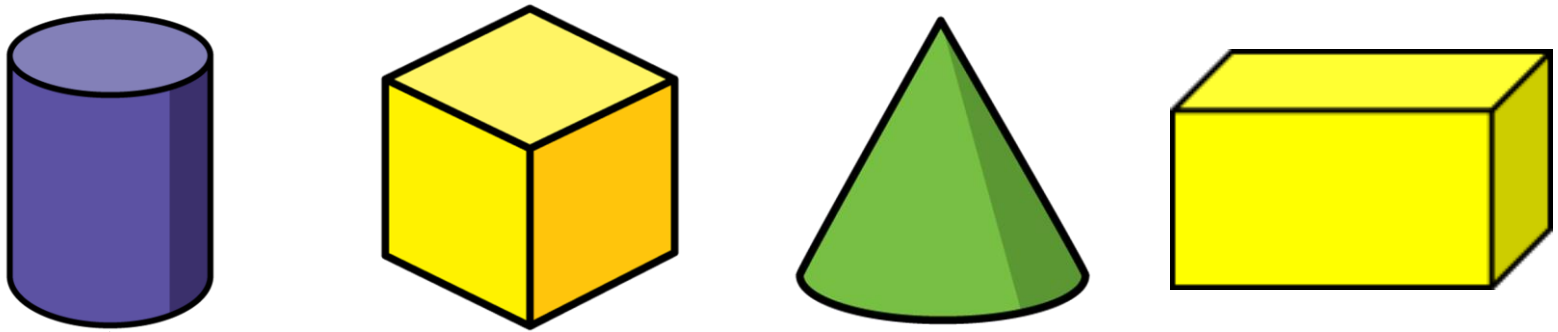

Match each shape to its name.

One has been done for you.

cuboid | cylinder | cube | cone

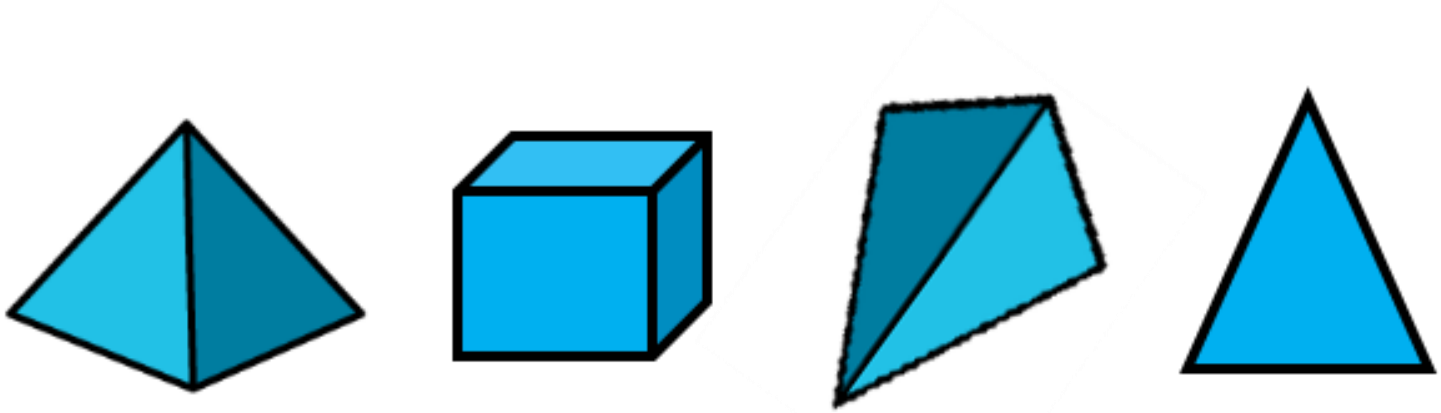

Circle the pyramids.

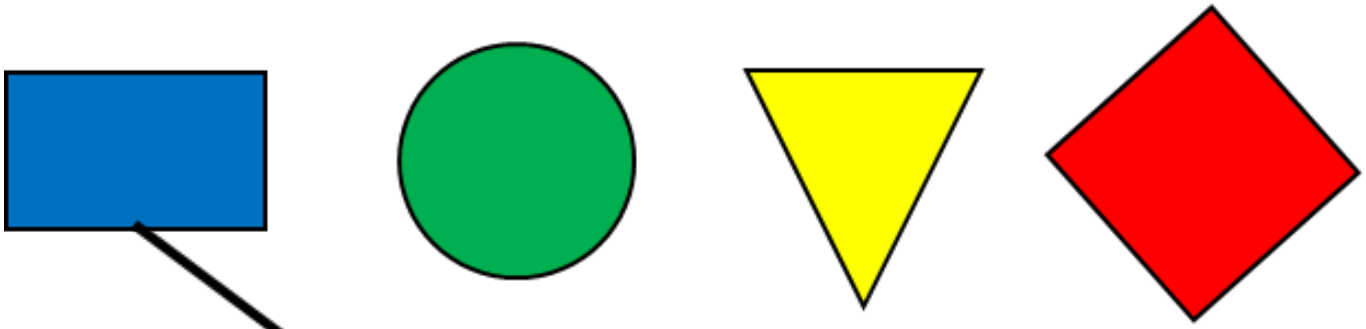

Match each shape to its name.

One has been done for you.

circle | rectangle | square | triangle

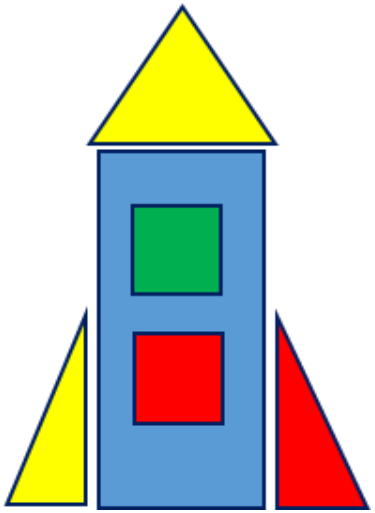

Ed makes a picture using shapes.

Complete the sentences to describe Ed's picture.

There are ☐ squares.

There are ☐ triangles.

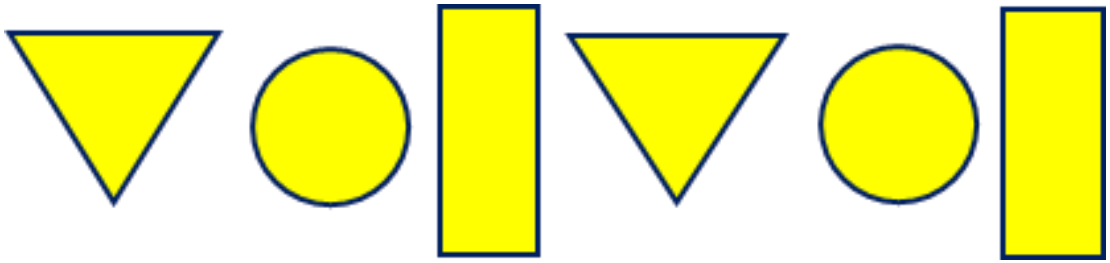

Sam has made a pattern.

Draw the next two shapes in the pattern.

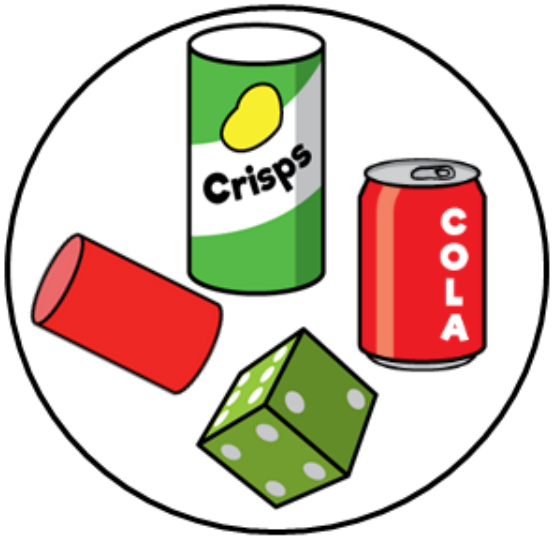

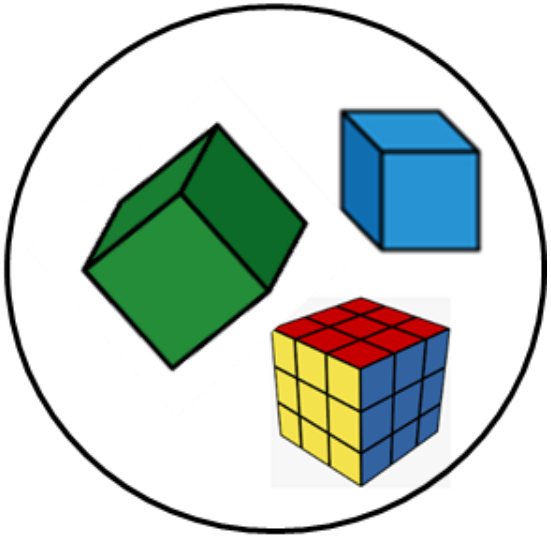

Seb has sorted some 3D shapes.

Put a cross on the shape in the wrong group.

Circle the shape which is not a triangle.

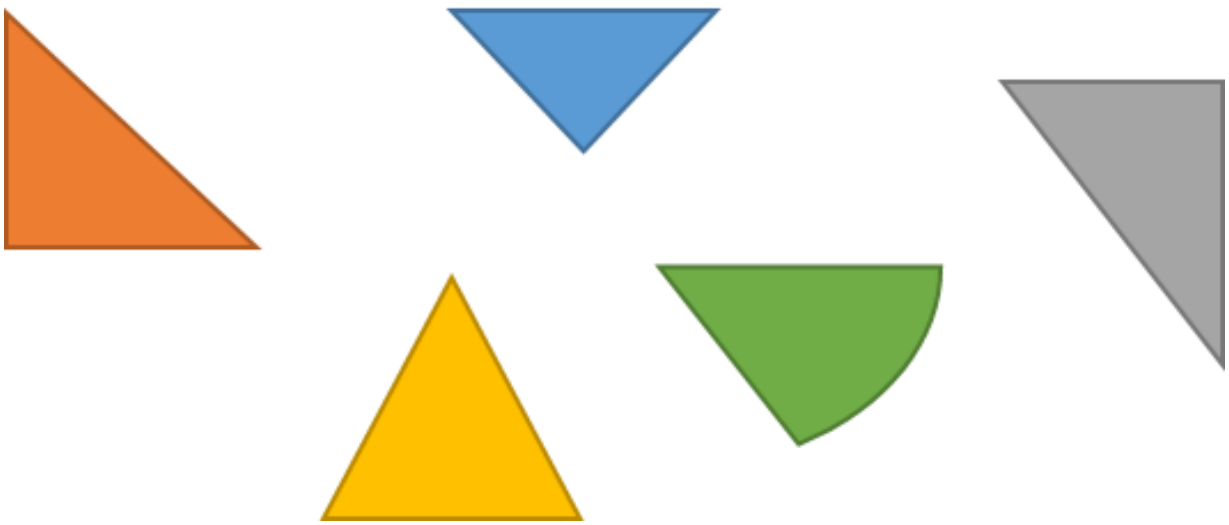

Mo covers part of a shape.

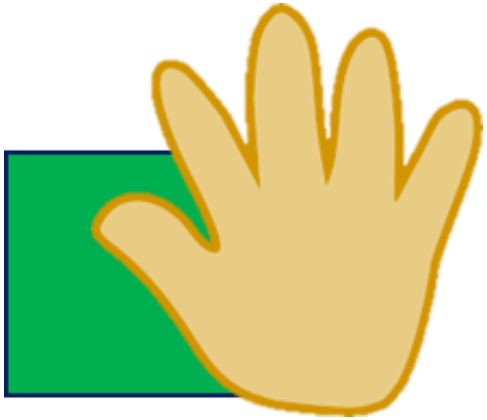

Tick all of the shapes it could be.

circle	rectangle	square	triangle