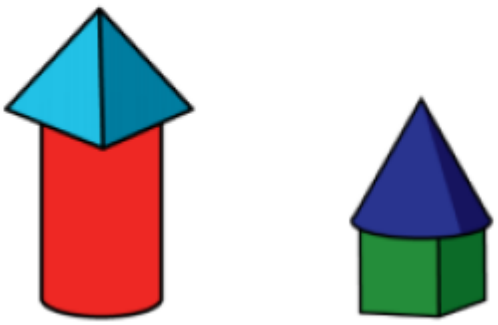

Tick the tallest tower

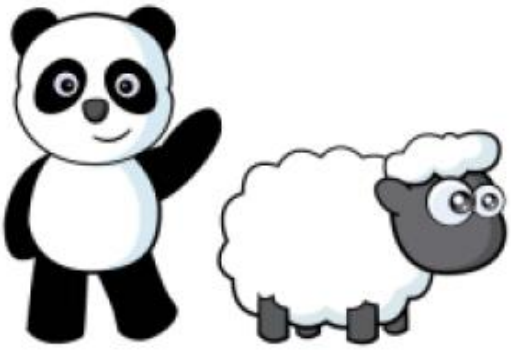

Complete the sentence using the word

taller or **shorter**

The sheep is _____ than the panda.

Circle the longest pencil.

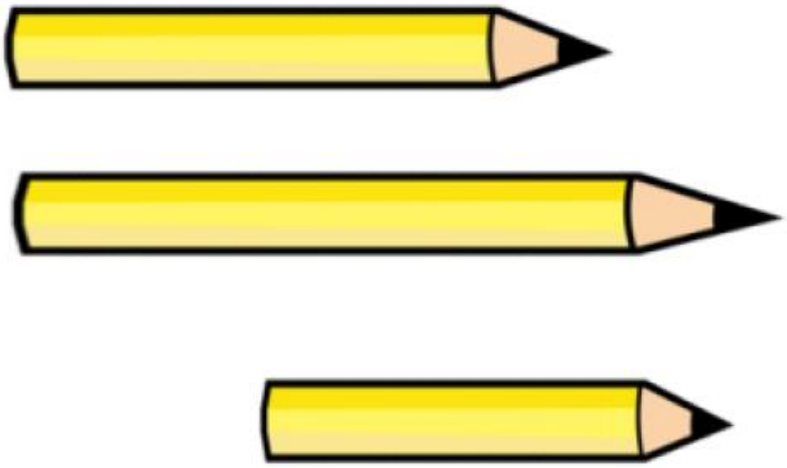

Dexter is measuring using squares.

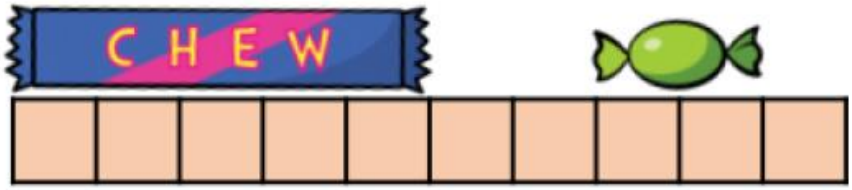

How many squares long is the 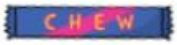 ? _____ squares

How many squares long is the 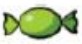 ? _____ squares

How much longer is the 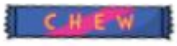 _____ squares

than the 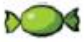 ?

Draw a shorter tree.

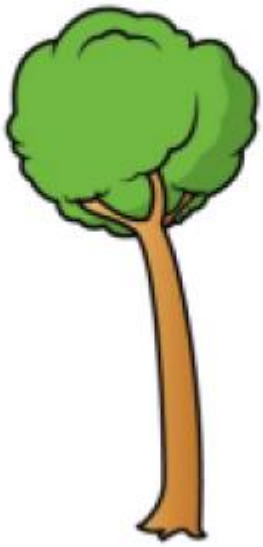

Tick the correct sentences.

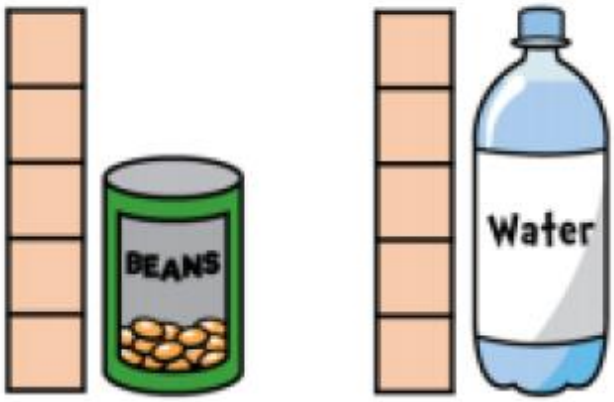

The 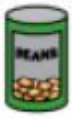 is 5 squares tall.

The 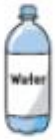 is 5 squares tall.

The 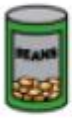 is 2 squares shorter than the 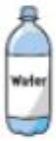

Ron measures some objects.

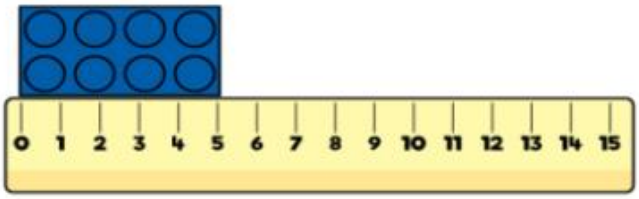

The 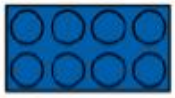 is ☐ cm long.

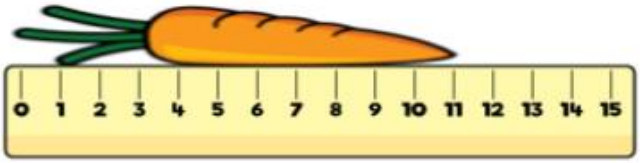

The 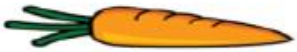 is ☐ cm long.

True or False ?

The 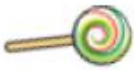 is 7cm long ?

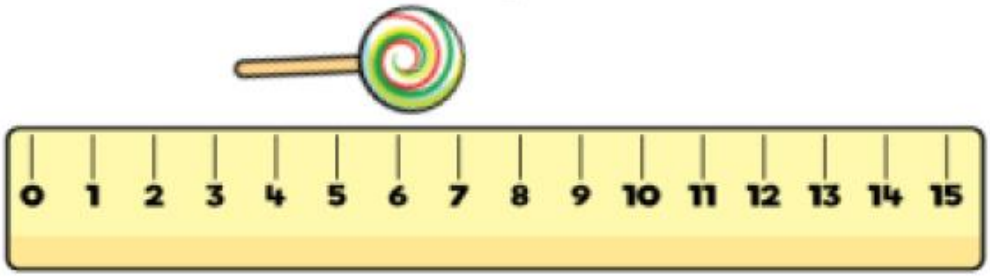

True False