Maths Resources – Monday Tally Charts

Vehicles on the road	Number of vehicles
Car	卌
Bike	III
Lorry	II
Bus	IIII
Motorbike	II

Pet Survey

Here is a tally chart of what pets the pupils in a class had.

Pet	Tally	Number of Pupils
Hamster	卌 IIII	
Dog	卌	
Cat	卌 II	
Bird	卌	5
Fish		2
None		9

Maths Resources – Tuesday Block Diagrams (modelling)

Vehicles on the road	Number of vehicles
Car	卌
Bike	III
Lorry	II
Bus	IIII
Motorbike	II

BLOCK DIAGRAM

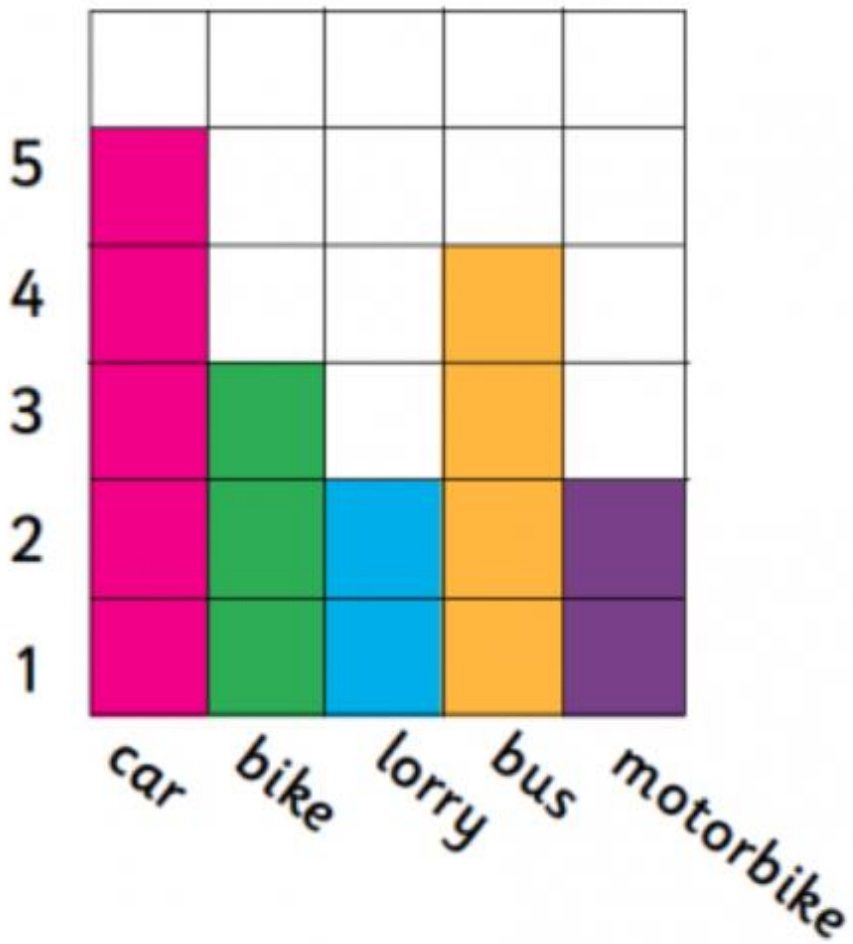

Yellow	Green	Red	Orange	Blue	Purple
𝍸 I	IIII	𝍸 III	𝍸	𝍸 II	IIII

Favourite Colours in Class 2

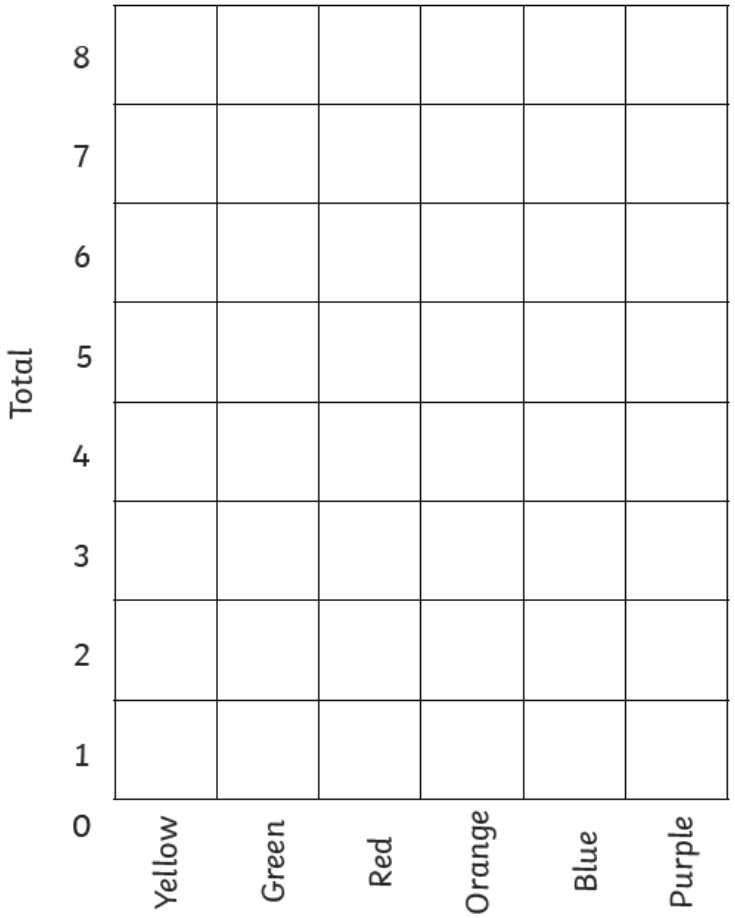

_____ children chose yellow.

_____ children chose green.

_____ children chose red.

_____ children chose orange.

_____ children chose blue.

_____ children chose purple.

Maths Resources – Wednesday Pictograms

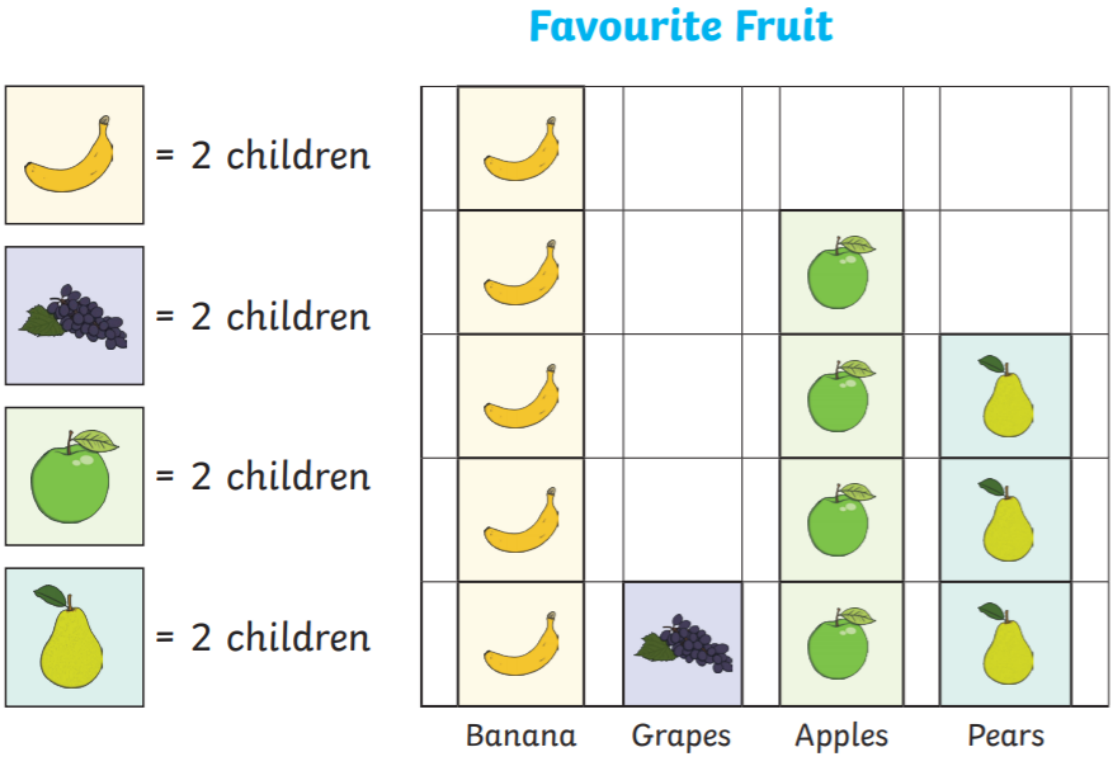

Counting Fruit

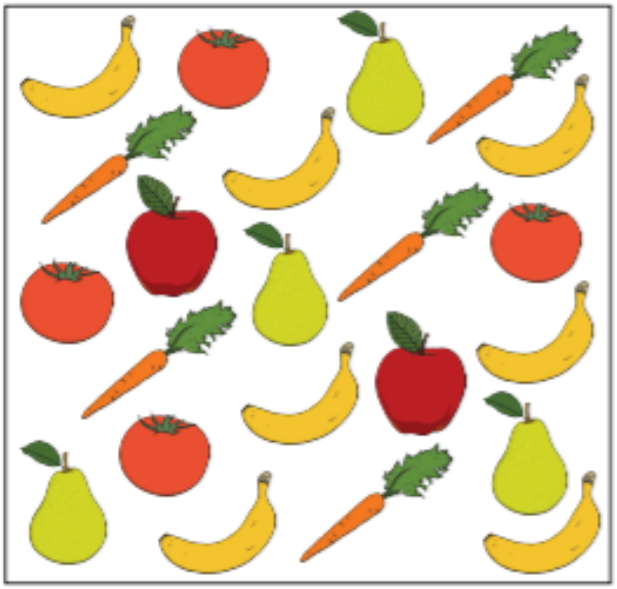

It is the end of the week and these are the fruits and vegetables left over from snack time at school. Create a tally chart to show what is left.

Tally Chart		
	Tally	Total

Now put your data into a pictogram. Draw the fruits into the boxes.

A pictogram showing _____

banana	**carrot**	**tomato**	**apple**	**pear**

Interpreting Scaled Pictograms

Learning Objective: I can interpret scaled pictograms

= 2 children

= 2 children

= 2 children

= 2 children

= 2 children

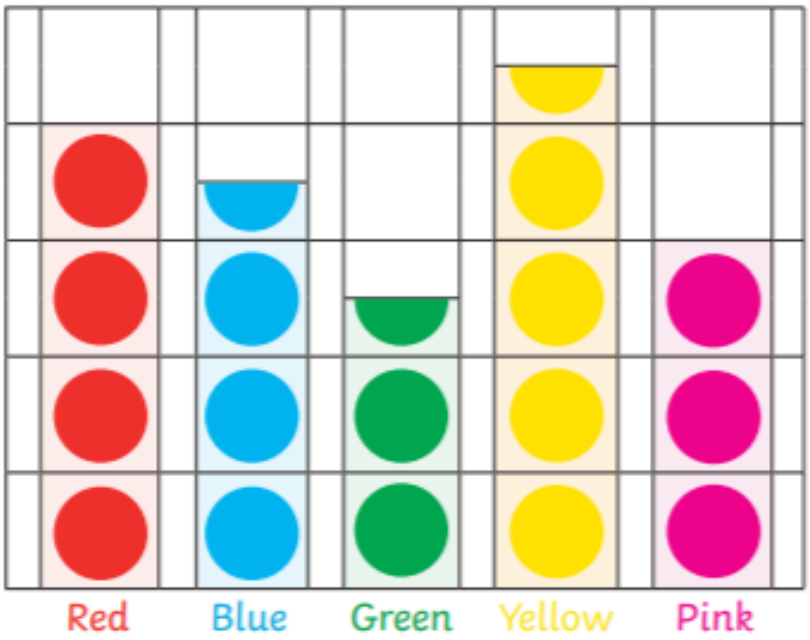

Answer the following questions.

What is the least favourite colour? _____

How many children chose yellow as their favourite colour? _____

How many fewer children chose green than blue as their favourite colour? _____

How many children chose pink and red as their favourite colour? _____

Write your own questions for a friend.

_____

_____

_____

Interpret Pictograms (2, 5 and 10)

Class A carried out surveys about children's favourite things.

Sport	Number of Children
Football	●●●●●●●
Rugby	●●◖
Tennis	●
Hockey	●◖

Key

● = 2 children

The most popular sport was _____.

_____ children chose hockey.

_____ more children chose football than rugby.

_____ children were included in the survey.

Orange Juice	Milk	Water	Lemonade
☺☺☺		☺	☺☺

Key

☺ = 5 children

What was the least popular drink? _____

How many children chose water and lemonade altogether? _____

What could the title of this pictogram be?

_____

Ice Cream Flavour	Number of Children
Chocolate	▲◢
Vanilla	▲◢
Strawberry	▲▲
Salted Caramel	▲▲▲▲▲

Key

▲ = 10 children

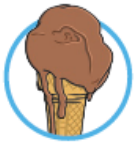

True or False?

15 children chose chocolate. _____

50 children chose strawberry and salted caramel altogether. _____

twinkl.com