Complete the number tracks.

				24	23				

36	35	34							

41	42	43							

7a. Count backwards using the number track. What number will you say after 30?

26	27	28	29	30	31	32	33	34	35	36	37

E

VF

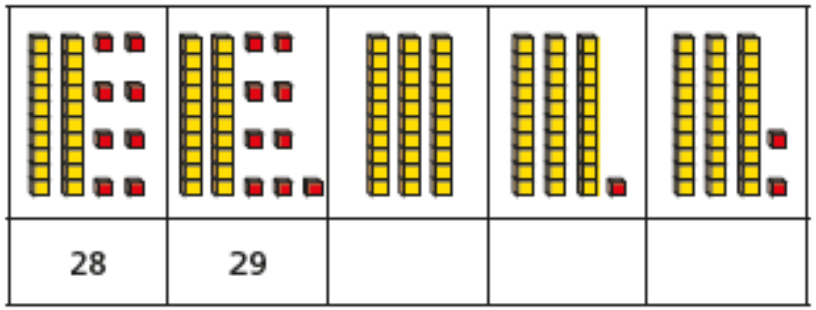

28	29			

12a.

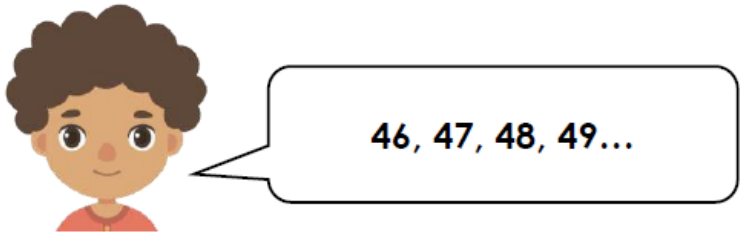

Lucas is counting forwards from 46.

He says,

What number will he say next?

GD

VF